Telling the Time in Five-Minute Intervals

I can tell and write the time in 5-minute intervals.

1) Write the time shown underneath each clock. Use this labelled clock to help.

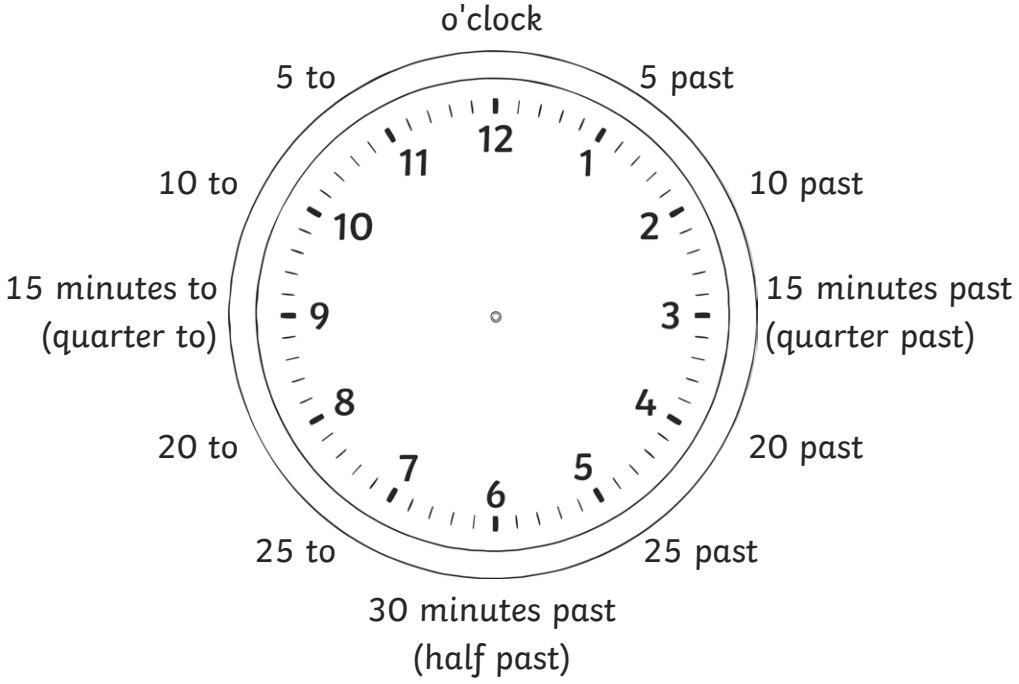

a)

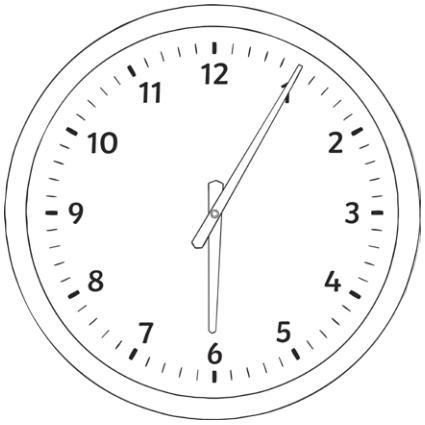

b)

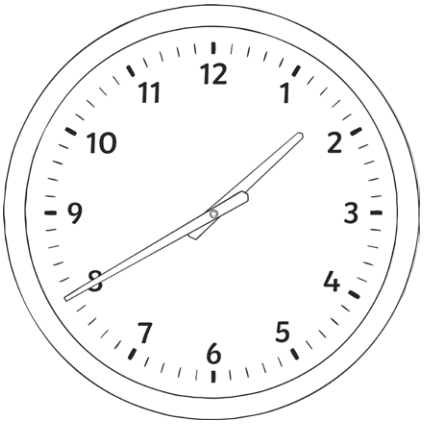

c)

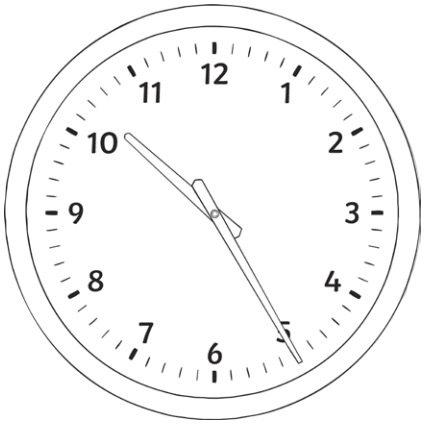

d)

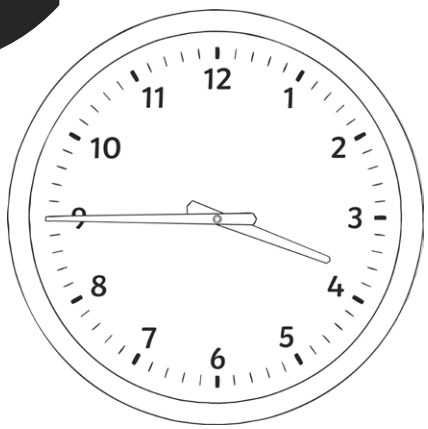

e)

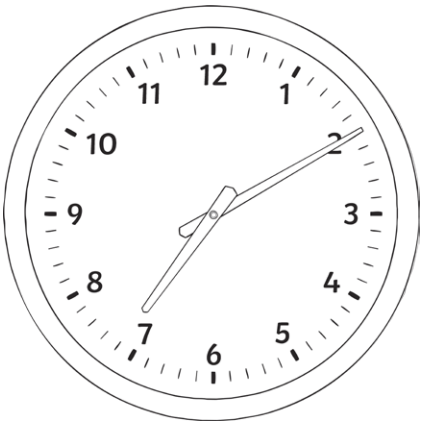

f)

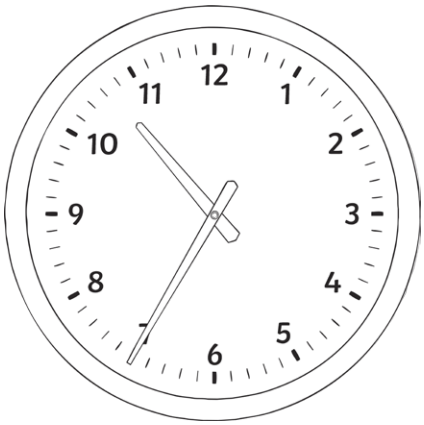

g)

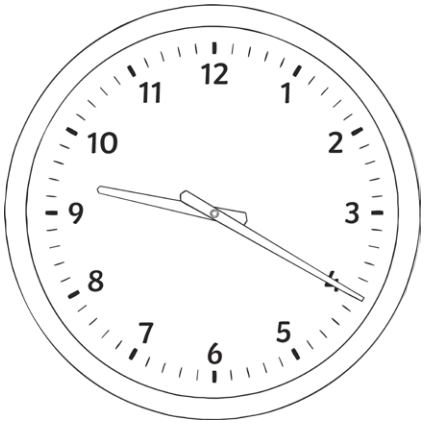

2) Draw hands on each clock to show the time.

a)

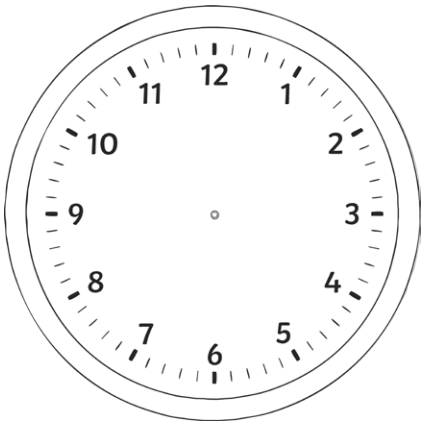

quarter to 6

b)

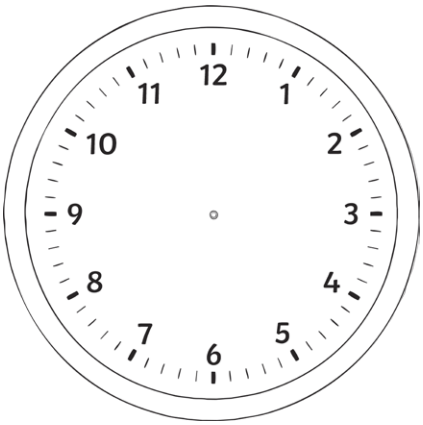

5 to 9

c)

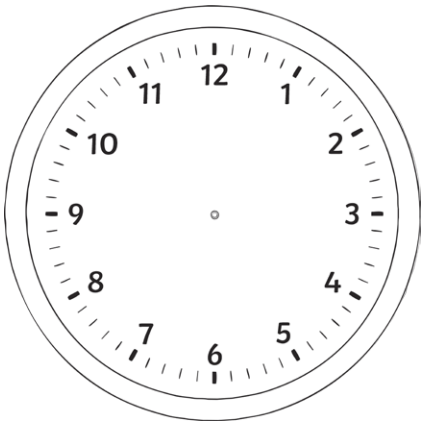

20 past 11

d)

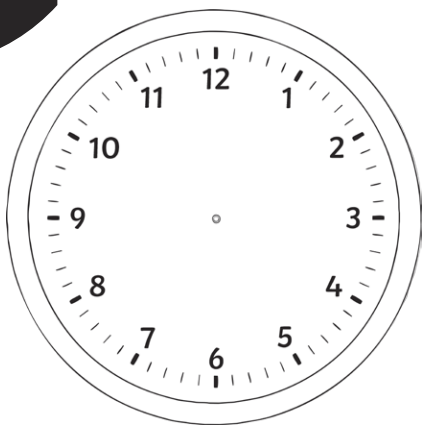

10 to 5

e)

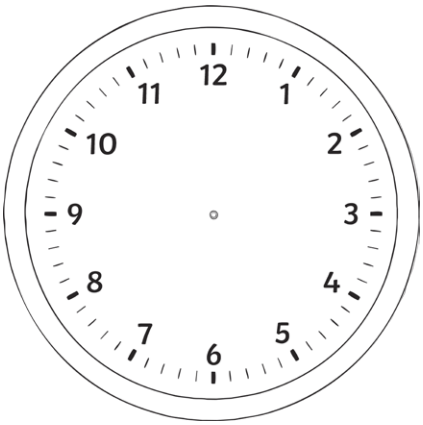

25 past 12

Telling the Time in Five-Minute Intervals

I can tell and write the time in 5-minute intervals.

1)

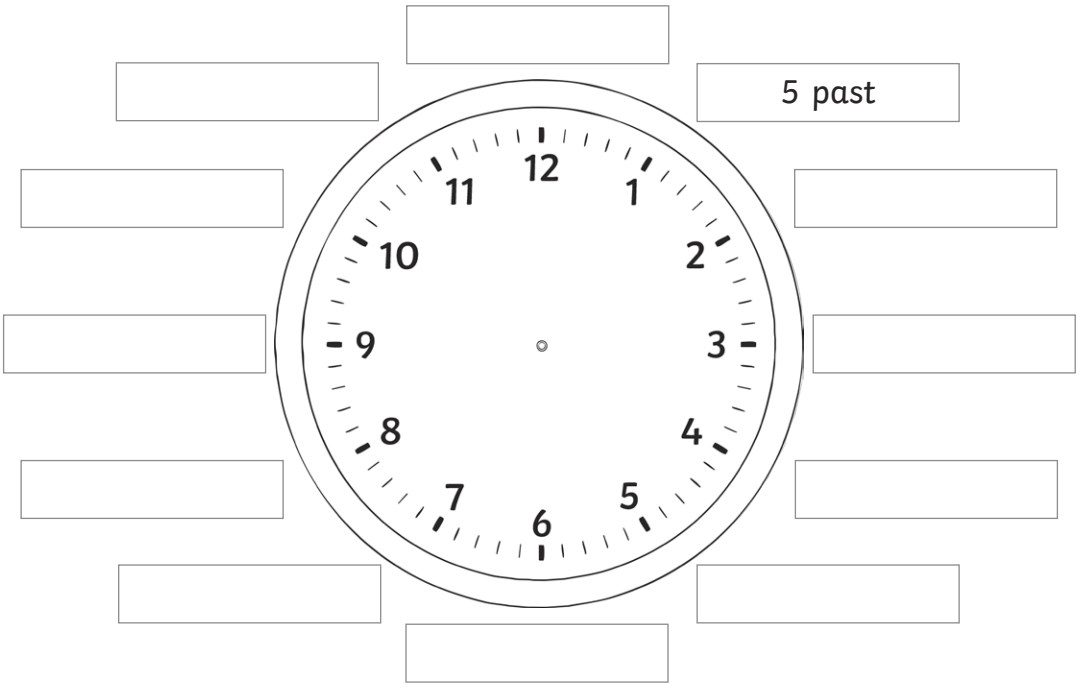

Label the outside of this clock to help you to tell the time in 5-minute intervals. The first one has been done for you.

2) Write the time shown underneath each clock.

a)

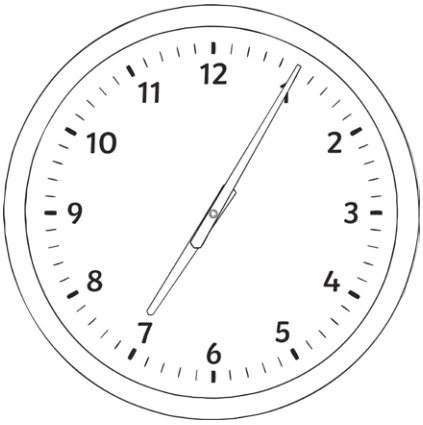

b)

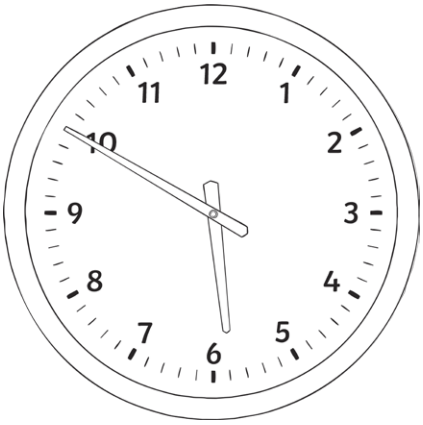

c)

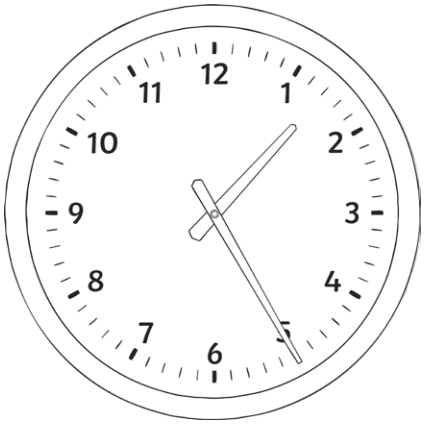

d)

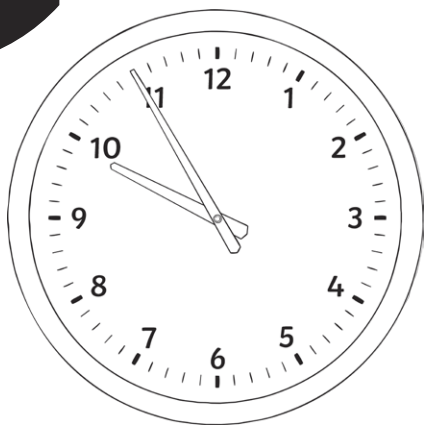

e)

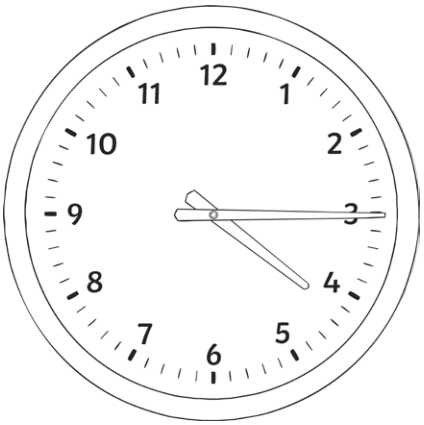

f)

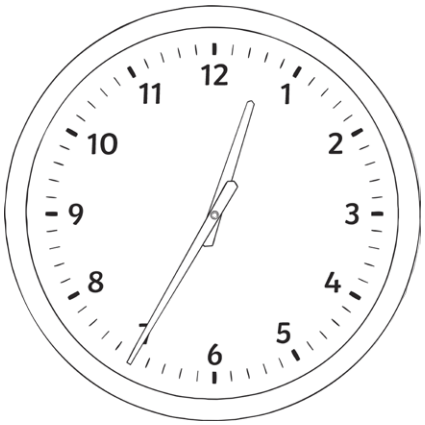

g)

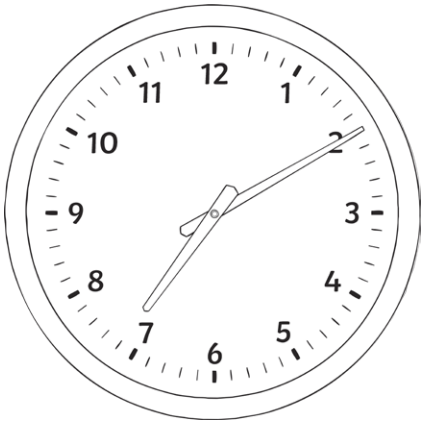

h)

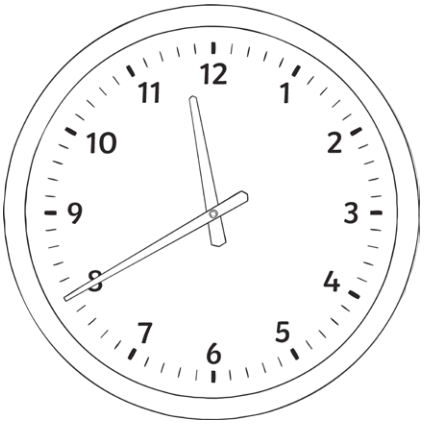

3) Draw hands on each clock to show the time.

a)

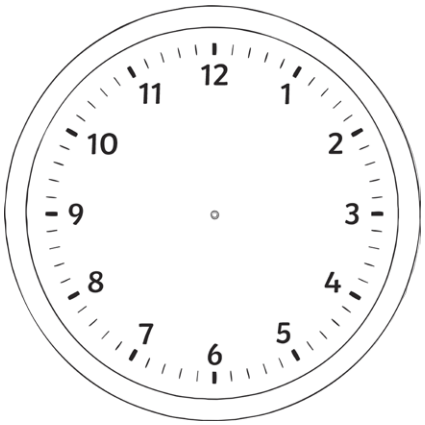

5 past 3

b)

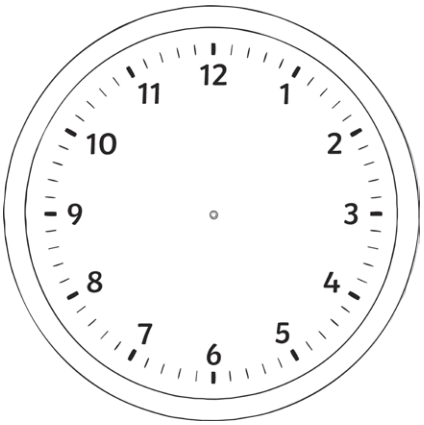

quarter to 6

c)

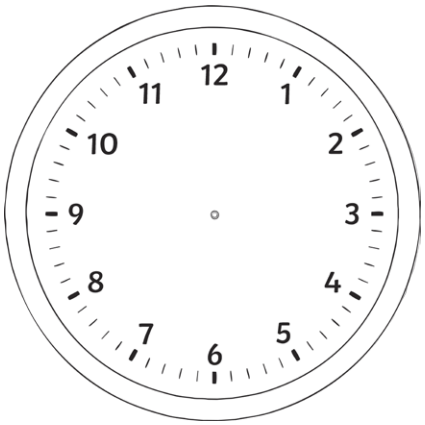

25 to 5

d)

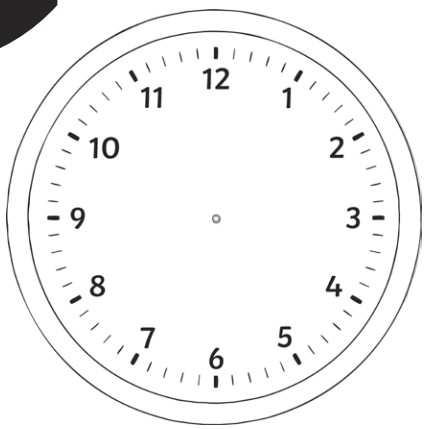

20 past 2

e)

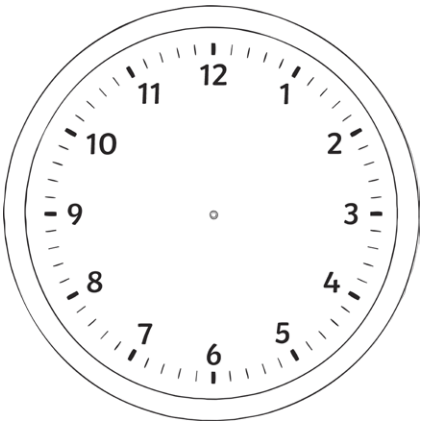

10 to 11

f)

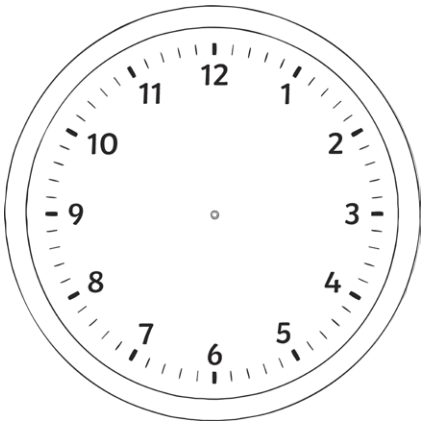

25 past 4

Telling the Time in Five-Minute Intervals

I can tell and write the time in 5-minute intervals.

1) Write the time shown underneath each clock.

a)

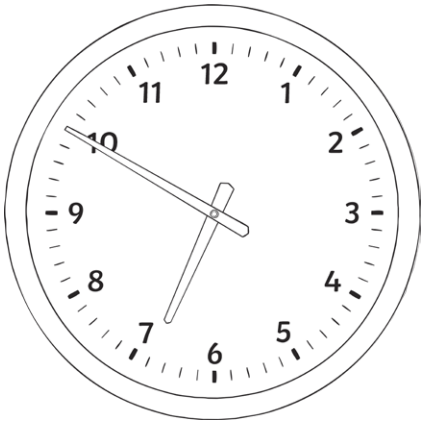

b)

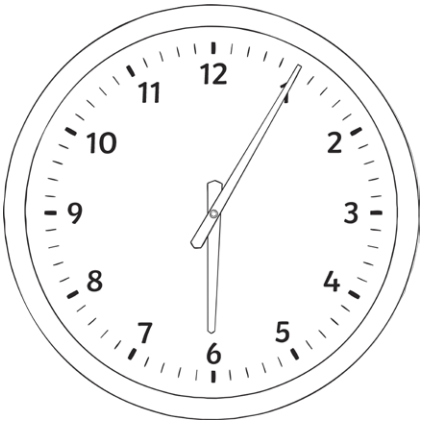

c)

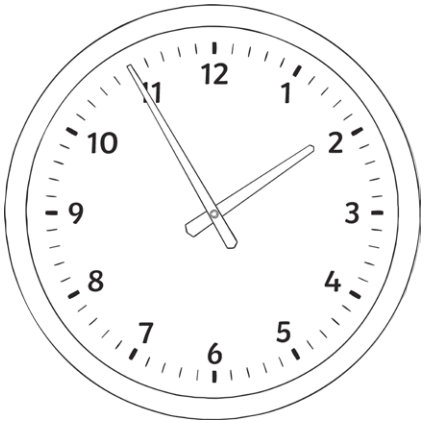

d)

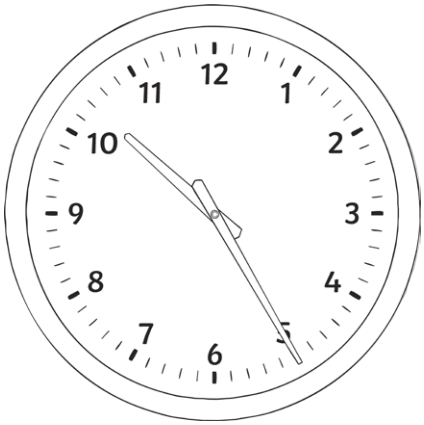

e)

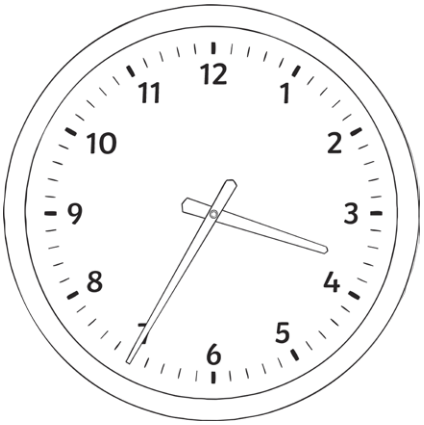

f)

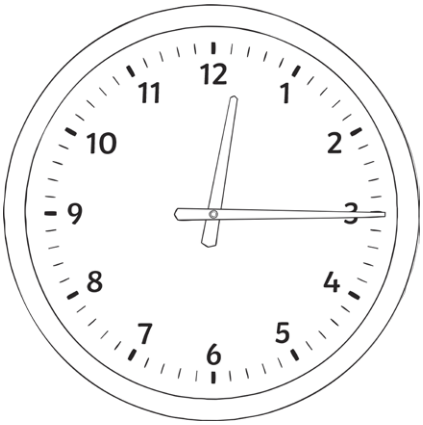

g)

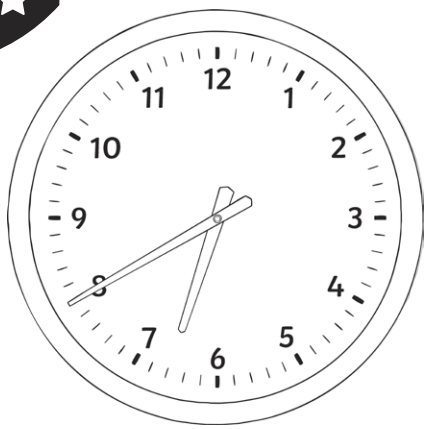

h)

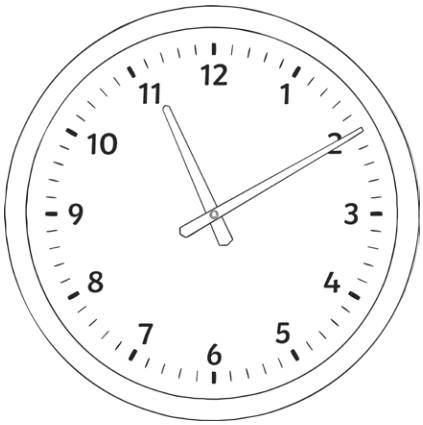

2) Draw hands on each clock to show the time.

a)

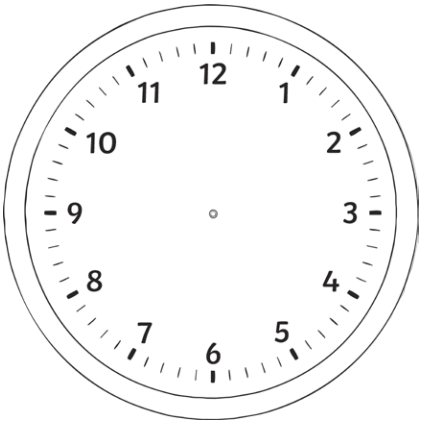

quarter to 3

b)

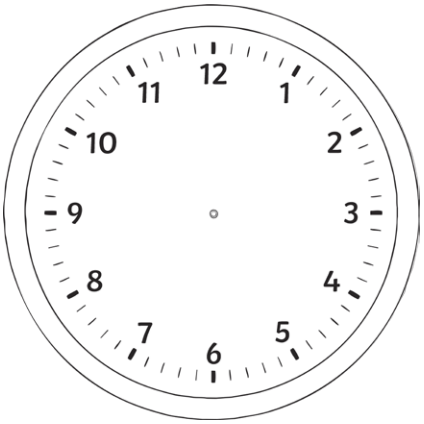

5 past 8

c)

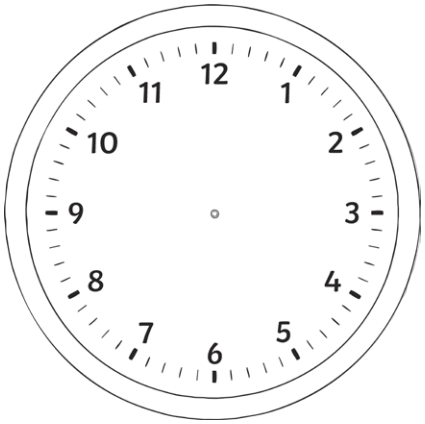

20 past 5

d)

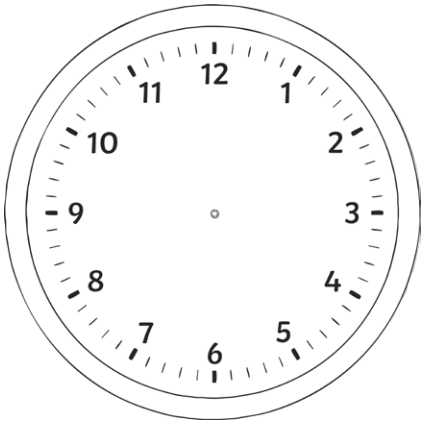

5 to 2

e)

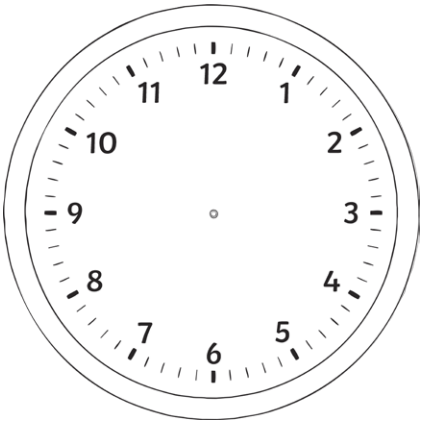

25 past 11

f)

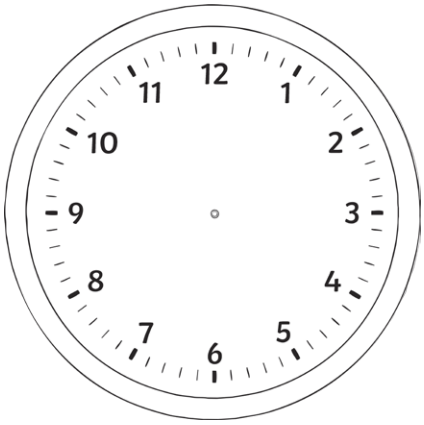

10 to 1

3) Answer each question by drawing hands on the clock and writing the time underneath.

a)

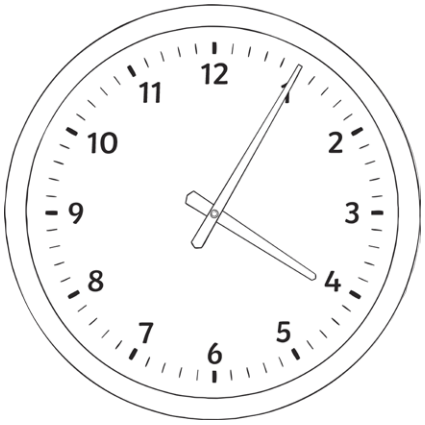

This is the time now:

What time will it be in 5 minutes?

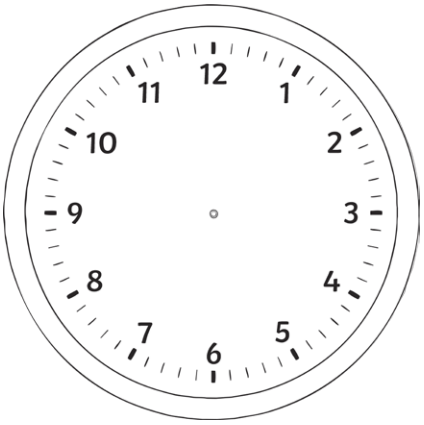

_____

b)

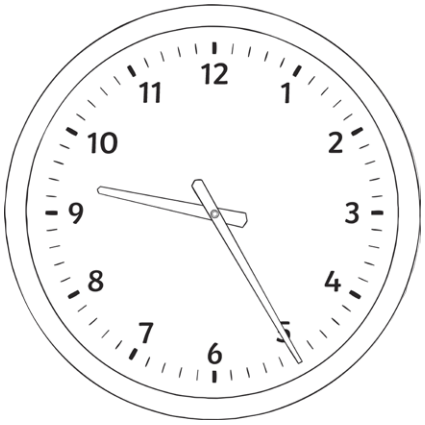

This is the time now:

What time will it be in 20 minutes?

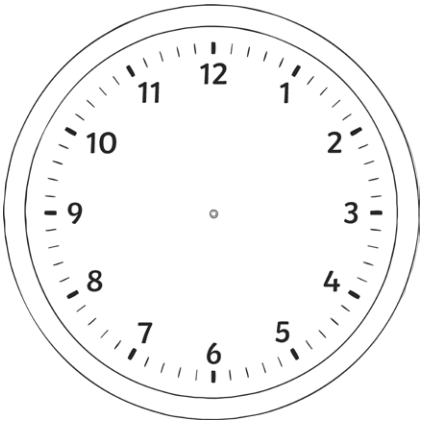

_____